Nine Solved and Nine Open Problems in Elementary Geometry

Florentin Smarandache
Math & Science Department
University of New Mexico, Gallup, USA

In this paper we review nine previous proposed and solved problems of elementary *2D* geometry [4] and [6], and we extend them either from triangles to polygons or polyhedrons, or from circles to spheres (from *2D-space* to *3D-space*), and make some comments, conjectures and open questions about them.

Problem 1.
We draw the projections M_i of a point M on the sides A_iA_{i+1} of the polygon $A_1...A_n$.
Prove that:

$$\|M_1A_1\|^2+...+\|M_nA_n\|^2=\|M_1A_2\|^2+...+\|M_{n-1}A_n\|^2+\|M_nA_1\|^2$$

Solution 1.

For all i we have:

$$\|MM_i\|^2=\|MA_i\|^2-\|A_iM_i\|^2=\|MA_{i+1}\|^2-\|A_{i+1}M_i\|^2$$

It results that:

$$\|M_iA_i\|^2-\|M_iA_{i+1}\|^2=\|MA_i\|^2-\|MA_{i+1}\|^2$$

From where:

$$\sum_i\left(\|M_iA_i\|^2-\|M_iA_{i+1}\|^2\right)=\sum_i\left(\|MA_i\|^2-\|MA_{i+1}\|^2\right)=0$$

Open Problem 1.

1.1. If we consider in a 3D-space the projections M_i of a point M on the *edges* A_iA_{i+1} of a polyhedron $A_1...A_n$ then what kind of relationship (similarly to the above) can we find?

1.2. But if we consider in a 3D-space the projections M_i of a point M on the *faces* F_i of a polyhedron $A_1...A_n$ with k≥4 faces, then what kind of relationship (similarly to the above) can we find?

Problem 2.

Let's consider a polygon (which has at least 4 sides) circumscribed to a circle, and D the set of its diagonals and the lines joining the points of contact of two non-adjacent sides. Then D contains at least 3 concurrent lines.

Solution 2.

Let n be the number of sides. If $n = 4$, then the two diagonals and the two lines joining the points of contact of two adjacent sides are concurrent (according to Newton's Theorem).

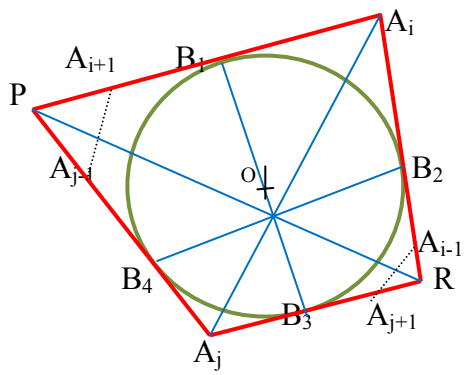

The case $n > 4$ is reduced to the previous case: we consider any polygon $A_1 ... A_n$ (see the figure)

circumscribed to the circle and we choose two vertices A_i, A_j $(i \neq j)$ such that

$$A_j\ A_{j-1} \cap A_i\ A_{i+1} = P$$

and

$$A_j\ A_{j+1} \cap A_i\ A_{i-1} = R$$

Let B_h, $h \in \{1, 2, 3, 4\}$ the contact points of the quadrilateral PA_jRA_i with the circle of center O. Because of the Newton's theorem, the lines $A_i\ A_j$, B_1B_3 and B_2B_4 are concurrent.

Open Problem 2.

2.1. In what conditions there are more than three concurrent lines?

2.2. What is the maximum number of concurrent lines that can exist (and in what conditions)?

2.3. What about an alternative of this problem: to consider instead of a circle an ellipse, and then a polygon *ellipsoscribed* (let's invent this word, *ellipso-scribed*, meaning a polygon whose all sides are tangent to an ellipse which inside of it): how many concurrent lines we can find among its diagonals and the lines connecting the point of contact of two non-adjacent sides?

2.4. What about generalizing this problem in a 3D-space: a sphere and a polyhedron circumscribed to it?

2.5. Or instead of a sphere to consider an ellipsoid and a polyhedron *ellipsoido-scribed* to it?

Of course, we can go by construction reversely: take a point inside a circle (similarly for an ellipse, a sphere, or ellipsoid), then draw secants passing through this point that intersect the

circle (ellipse, sphere, ellipsoid) into two points, and then draw tangents to the circle (or ellipse), or tangent planes to the sphere or ellipsoid) and try to construct a polygon (or polyhedron) from the intersections of the tangent lines (or of tangent planes) if possible.

For example, a regular polygon (or polyhedron) has a higher chance to have more concurrent such lines.

In the 3D space, we may consider, as alternative to this problem, the intersection of planes (instead of lines).

Problem 3.
In a triangle ABC let's consider the Cevians AA', BB' and CC' that intersect in P. Calculate the minimum value of the expressions:

$$E(P)=\frac{\|PA\|}{\|PA'\|}+\frac{\|PB\|}{\|PB'\|}+\frac{\|PC\|}{\|PC'\|}$$

and

$$F(P)=\frac{\|PA\|}{\|PA'\|}\cdot\frac{\|PB\|}{\|PB'\|}\cdot\frac{\|PC\|}{\|PC'\|}$$

where $A'\in[BC]$, $B'\in[CA]$, $C'\in[AB]$.

Solution 3.
We'll apply the theorem of Van Aubel three times for the triangle ABC, and it results:

$$\frac{\|PA\|}{\|PA'\|}=\frac{\|AC'\|}{\|C'B\|}+\frac{\|AB'\|}{\|B'C\|}$$
$$\frac{\|PB\|}{\|PB'\|}=\frac{\|BA'\|}{\|A'C\|}+\frac{\|BC'\|}{\|C'A\|}$$
$$\frac{\|PC\|}{\|PC'\|}=\frac{\|CA'\|}{\|A'B\|}+\frac{\|CB'\|}{\|B'A\|}$$

If we add these three relations and we use the notation

$$\frac{\|AC'\|}{\|C'B\|}=x>0,\ \frac{\|AB'\|}{\|B'C\|}=y>0,\ \frac{\|BA'\|}{\|A'C\|}=z>0$$

then we obtain:

$$E(P)=\left(x+\frac{1}{y}\right)+\left(x+\frac{1}{y}\right)+\left(z+\frac{1}{z}\right)\geq 2+2+2=6$$

The minimum value will be obtained when $x=y=z=1$, therefore when P will be the gravitation center of the triangle.

When we multiply the three relations we obtain

$$F(P)=\left(x+\frac{1}{y}\right)\cdot\left(x+\frac{1}{y}\right)\cdot\left(z+\frac{1}{z}\right)\geq 8$$

Open Problem 3.

3.1. Instead of a triangle we may consider a polygon $A_1A_2\ldots A_n$ and the lines A_1A_1', A_2A_2', …, A_nA_n' that intersect in a point P.
Calculate the minimum value of the expressions:

$$E(P)=\frac{\|PA_1\|}{\|PA_1'\|}+\frac{\|PA_2\|}{\|PA_2'\|}+\ldots+\frac{\|PA_n\|}{\|PA_n'\|}$$

$$F(P)=\frac{\|PA_1\|}{\|PA_1'\|}\cdot\frac{\|PA_2\|}{\|PA_2'\|}\cdot\ldots\cdot\frac{\|PA_n\|}{\|PA_n'\|}$$

3.2. Then let's generalize the problem in the 3D space, and consider the polyhedron $A_1A_2\ldots A_n$ and the lines A_1A_1', A_2A_2', …, A_nA_n' that intersect in a point P. Similarly, calculate the minimum of the expressions E(P) and F(P).

Problem 4.

If the points A_1, B_1, C_1 divide the sides BC, CA respectively AB of a triangle in the same ratio $k>0$, determine the minimum of the following expression:

$$\|AA_1\|^2+\|BB_1\|^2+\|CC_1\|^2.$$

Solution 4.

Suppose $k>0$ because we work with distances.

$$\|BA_1\|=k\|BC\|,\ \ \|CB_1\|=k\|CA\|,\ \ \|AC_1\|=k\|AB\|$$

We'll apply tree times Stewart's theorem in the triangle ABC, with the segments AA_1, BB_1, respectively CC_1:

$$\|AB\|^2\cdot\|BC\|(1-k)+\|AC\|^2\cdot\|BC\|k-\|AA_1\|^2\cdot\|BC\|=\|BC\|^3(1-k)k$$

where

$$\|AA_1\|^2=(1-k)\|AB\|^2+k\|AC\|^2-(1-k)k\|BC\|^2$$

similarly,

$$\|BB_1\|^2=(1-k)\|BC\|^2+k\|BA\|^2-(1-k)k\|AC\|^2$$

$$\|CC_1\|^2=(1-k)\|CA\|^2+k\|CB\|^2-(1-k)k\|AB\|^2$$

By adding these three equalities we obtain:

$$\|AA_1\|^2+\|BB_1\|^2+\|CC_1\|^2=\left(k^2-k+1\right)\left(\|AB\|^2+\|BC\|^2+\|CA\|^2\right),$$

which takes the minimum value when $k=\frac{1}{2}$, which is the case when the three lines from the enouncement are the medians of the triangle.

The minimum is $\frac{3}{4}\left(\|AB\|^2+\|BC\|^2+\|CA\|^2\right)$.

Open Problem 4.

4.1. If the points A_1', A_2', …, A_n' divide the sides A_1A_2, A_2A_3, …, A_nA_1 of a polygon in the same ratio k>0, determine the minimum of the expression:

$$\|A_1A_1'\|^2+\|A_2A_2'\|^2+\ldots+\|A_nA_n'\|^2.$$

4.2. Similarly question if the points A_1', A_2', …, A_n' divide the sides A_1A_2, A_2A_3, …, A_nA_1 in the positive ratios k_1, k_2, …, k_n respectively.

4.3. Generalize this problem for polyhedrons.

Problem 5.

In the triangle ABC we draw the lines AA_1, BB_1, CC_1 such that

$$\|A_1B\|^2+\|B_1C\|^2+\|C_1A\|^2=\|AB_1\|^2+\|BC_1\|^2+\|CA_1\|^2.$$

In what conditions these three Cevians are concurrent?

Partial Solution 5.

They are concurrent for example when A_1, B_1, C_1 are the legs of the medians of the triangle BCA. Or, as Prof. Ion Pătrașcu remarked, when they are the legs of the heights in an acute angle triangle BCA .

More general.

The relation from the problem can be written also as:

$$a\left(\|A_1B\|-\|A_1C\|\right)+b\left(\|B_1C\|-\|C_1A\|\right)+c\left(\|C_1A\|-\|C_1B\|\right)=0,$$

where a, b, c are the sides of the triangle.

We'll denote the three above terms as α, β, and respective γ, such that $\alpha+\beta+\gamma=0$.

$$\alpha=a\left(\|A_1B\|-\|A_1C\|\right)\Leftrightarrow\frac{\alpha}{a}=\|A_1B\|-\|A_1C\|-2\|A_1C\|$$

where

$$\frac{\alpha}{a^2}=\frac{a-2\|A_1C\|}{a}\Leftrightarrow\frac{a^2}{a^2-\alpha}=\frac{a}{2\|A_1C\|}\Leftrightarrow\frac{a}{2\|A_1C\|}=\frac{2a^2}{a^2-\alpha}\Leftrightarrow\frac{2a^2-a^2+\alpha}{a^2-\alpha}=\frac{a-\|A_1C\|}{\|A_1C\|}$$

Then

$$\frac{\|A_1B\|}{\|A_1C\|}=\frac{a^2+\alpha}{a^2-\alpha}.$$

Similarly:

$$\frac{\|B_1C\|}{\|B_1A\|}=\frac{b^2+\beta}{b^2-\beta} \text{ and } \frac{\|C_1A\|}{\|C_1B\|}=\frac{c^2+\gamma}{c^2-\gamma}$$

In conformity with Ceva's theorem, the three lines from the problem are concurrent if and only if:

$$\frac{\|A_1B\|}{\|A_1C\|}\cdot\frac{\|B_1C\|}{\|B_1A\|}\cdot\frac{\|C_1A\|}{\|C_1B\|}=1 \Leftrightarrow \left(a^2+\alpha\right)\left(b^2+\beta\right)\left(c^2+\gamma\right)=\left(a^2-\alpha\right)\left(b^2-\beta\right)\left(c^2-\gamma\right)$$

Unsolved Problem 5.

Generalize this problem for a polygon.

Problem 6.

In a triangle we draw the Cevians AA_1, BB_1, CC_1 that intersect in P. Prove that

$$\frac{PA}{PA_1}\cdot\frac{PB}{PB_1}\cdot\frac{PC}{PC_1}=\frac{AB\cdot BC\cdot CA}{A_1B\cdot B_1C\cdot C_1A}$$

Solution 6.

In the triangle ABC we apply the Ceva's theorem:

$$AC_1\cdot BA_1\cdot CB_1=-AB_1\cdot CA_1\cdot BC_1 \qquad (1)$$

In the triangle AA_1B, cut by the transversal CC_1, we'll apply the Menelaus' theorem:

$$AC_1\cdot BC\cdot A_1P=AP\cdot A_1C\cdot BC_1 \qquad (2)$$

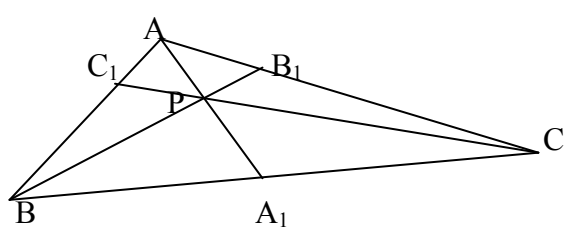

In the triangle BB_1C, cut by the transversal AA_1, we apply again the Menelaus' theorem:

$$BA_1\cdot CA\cdot B_1P=BP\cdot B_1A\cdot CA_1 \qquad (3)$$

We apply one more time the Menelaus' theorem in the triangle CC_1A cut by the transversal BB_1:

$$AB\cdot C_1P\cdot CB_1=AB_1\cdot CP\cdot C_1B \qquad (4)$$

We divide each relation (2), (3), and (4) by relation (1), and we obtain:

$$\frac{PA}{PA_1} = \frac{BC}{BA_1} \cdot \frac{B_1A}{B_1C} \tag{5}$$

$$\frac{PB}{PB_1} = \frac{CA}{CB_1} \cdot \frac{C_1B}{C_1A} \tag{6}$$

$$\frac{PC}{PC_1} = \frac{AB}{AC_1} \cdot \frac{A_1C}{A_1B} \tag{7}$$

Multiplying (5) by (6) and by (7), we have:

$$\frac{PA}{PA_1} \cdot \frac{PB}{PB_1} \cdot \frac{PC}{PC_1} = \frac{AB \cdot BC \cdot CA}{A_1B \cdot B_1C \cdot C_1A} \cdot \frac{AB_1 \cdot BC_1 \cdot CA_1}{A_1B \cdot B_1C \cdot C_1A}$$

but the last fraction is equal to 1 in conformity to Ceva's theorem.

Unsolved Problem 6.

Generalize this problem for a polygon.

Problem 7.

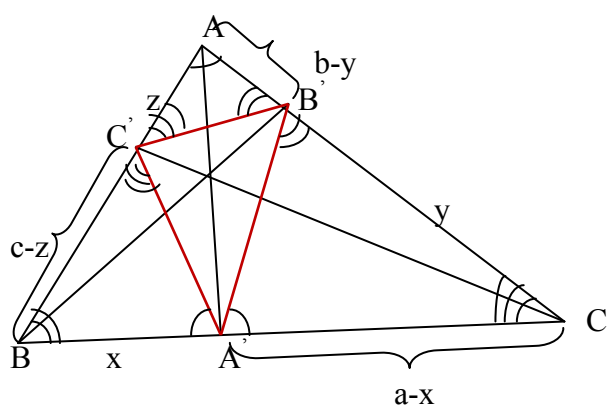

Given a triangle ABC whose angles are all acute (acute triangle), we consider $A'B'C'$, the triangle formed by the legs of its altitudes.

In which conditions the expression:

$$\|A'B'\| \cdot \|B'C'\| + \|B'C'\| \cdot \|C'A'\| + \|C'A'\| \cdot \|A'B'\|$$

is maximum?

Solution 7.

We have

$$\Delta ABC \sim \Delta A'B'C' \sim \Delta AB'C \sim \Delta A'BC' \tag{1}$$

We note

$$\|BA'\| = x, \ \|CB'\| = y, \ \|AC'\| = z .$$

It results that

$$\|A'C\| = a - x,\ \|B'A\| = b - y,\ \|C'B\| = c - z$$

$$\widehat{BAC} = \widehat{B'A'C} = \widehat{BA'C'};\ \widehat{ABC} = \widehat{AB'C'} = \widehat{A'B'C'};\ \widehat{BCA} = \widehat{BC'A'} = \widehat{B'C'A}$$

From these equalities it results the relation (1)

$$\Delta A'BC' \sim \Delta A'B'C \Rightarrow \frac{\|A'C'\|}{a-x} = \frac{x}{\|A'B'\|} \tag{2}$$

$$\Delta A'B'C \sim \Delta AB'C' \Rightarrow \frac{\|A'C'\|}{z} = \frac{c-z}{\|B'C'\|} \tag{3}$$

$$\Delta AB'C' \sim \Delta A'B'C \Rightarrow \frac{\|B'C'\|}{y} = \frac{b-y}{\|A'B'\|} \tag{4}$$

From (2), (3) and (4) we observe that the sum of the products from the problem is equal to:

$$x(a-x) + y(b-y) + z(c-z) = \frac{1}{4}\left(a^2+b^2+c^2\right) - \left(x-\frac{a}{2}\right)^2 - \left(y-\frac{b}{2}\right)^2 - \left(z-\frac{c}{2}\right)^2$$

which will reach its maximum as long as $x = \frac{a}{2},\ y = \frac{b}{2},\ z = \frac{c}{2}$, that is when the altitudes' legs are in the middle of the sides, therefore when the ΔABC is equilateral. The maximum of the expression is $\frac{1}{4}\left(a^2+b^2+c^2\right)$.

Conclusion[1]: If we note the lengths of the sides of the triangle ΔABC by ||AB|| = c, ||BC|| = a, ||CA|| = b, and the lengths of the sides of its orthic triangle ΔA`B`C` by ||A`B`|| = $c$`, ||B`C`|| = a`, ||C`A`|| = $b$`, then we proved that:

$$4(a`b` + b`c` + c`a`) \le a^2 + b^2 + c^2.$$

Unsolved Problems 7.

7.1. Generalize this problem to polygons. Let $A_1A_2\ldots A_m$ be a polygon and P a point inside it. From P, which is called a pedal point, we draw perpendiculars on each side A_iA_{i+1} of the polygon and we note by A_i' the intersection between the perpendicular and the side A_iA_{i+1}. Let's extend the definition of pedal triangle to a **pedal polygon** in a straight way: i.e. the polygon formed by the orthogonal projections of a pedal point on the sides of the polygon. The pedal polygon $A_1'A_2'\ldots A_m'$ is formed. What properties does this pedal polygon have?

7.2. Generalize this problem to polyhedrons. Let $A_1A_2\ldots A_n$ be a polyhedron and P a point inside it. From P we draw perpendiculars on each edge A_iA_j of the polyhedron and we note by A_{ij}' the intersection between the perpendicular and the side A_iA_{ij}. Let's name the

[1] This is called the **Smarandache's Orthic Theorem** (see [2], [3]).

new formed polyhedron an **edge pedal polyhedron**, $A_1'A_2'\ldots A_n'$. What properties does this edge pedal polyhedron have?

7.3. Generalize this problem to polyhedrons in a different way. Let $A_1A_2\ldots A_n$ be a poliyhedron and P a point inside it. From P we draw perpendiculars on each polyhedron face F_i and we note by A_i' the intersection between the perpendicular and the side F_i. Let's call the new formed polyhedron a **face pedal polyhedron**, which is $A_1'A_2'\ldots A_p'$, where p is the number of polyhedron's faces. What properties does this face pedal polyhedron have?

Problem 8.

Given the distinct points $A_1,\ldots,A_n$ on the circumference of a circle with the center in O and of ray R.

Prove that there exist two points A_i, A_j such that $\left\|\overrightarrow{OA_i}+\overrightarrow{OA_j}\right\| \geq 2R\cos\frac{180^o}{n}$

Solution 8.

Because

$$\sphericalangle A_1OA_2 + \sphericalangle A_2OA_3 + \ldots + \sphericalangle A_{n-1}OA_n + \sphericalangle A_nOA_1 = 360^o$$

and $\forall i \in \{1,2,\ldots,n\}$, $\sphericalangle A_iOA_{i+2} > 0^o$, it result that it exist at least one angle $\sphericalangle A_iOA_j \leq \frac{360^o}{n}$ (otherwise it follows that $S > \frac{360^0}{n}\cdot n = 360^o$).

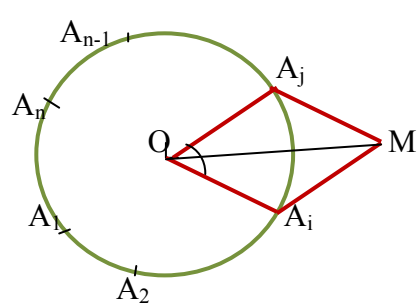

$$\overrightarrow{OA_i}+\overrightarrow{OA_j}=\overrightarrow{OM} \Rightarrow \left\|\overrightarrow{OA_i}+\overrightarrow{OA_j}\right\| = \left\|\overrightarrow{OM}\right\|$$

The quadrilateral OA_iMA_j is a rhombus. When α is smaller, $\left\|\overrightarrow{OM}\right\|$ is greater. As $\alpha \leq \frac{360^o}{n}$, it results that: $\left\|\overrightarrow{OM}\right\| = 2R\cos\frac{\alpha}{2} \geq 2R\cos\frac{180^o}{n}$.

Open Problem 8:

Is it possible to find a similar relationship in an ellipse? (Of course, instead of the circle's radius R one should consider the ellipse's axes a and b.)

Problem 9:

Through one of the intersecting points of two circles we draw a line that intersects a second time the circles in the points M_1 and M_2 respectively. Then the geometric locus of the point M which divides the segment M_1M_2 in a ratio k (i.e. $M_1M = k \cdot MM_2$) is the circle of center O (where O is the point that divides the segment of line that connects the two circle centers O_1 and respectively O_2 into the ratio k, i.e. $O_1O = k \cdot OO_2$) and radius OA, without the points A and B.

Proof

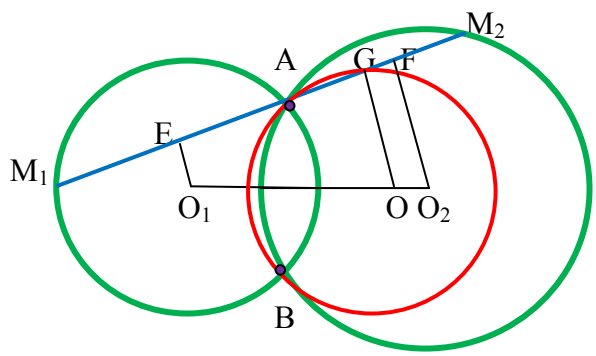

Fig. 1.

Let $O_1E \perp M_1M_2$ and $O_2F \perp M_1M_2$. Let $O \in O_1O_2$ such that $O_1O = k \cdot OO_2$ and $M \in M_1M_2$, where $M_1M = k \cdot MM_2$.

We construct $OG \perp M_1M_2$ and we make the notations: $M_1E \equiv EA = x$ and $AF \equiv FM_2 = y$.

Then, $AG \equiv GM$, because

$$AG = EG - EA = \frac{k}{k+1}(x+y) - x = \frac{-x+ky}{k+1}$$

and

$$GM = M_1M - M_1A - AG = \frac{k}{k+1}(2x+2y) - 2x - \frac{-x+ky}{k+1} = \frac{-x+ky}{k+1}.$$

Therefore we also have $OM \equiv OA$.

The geometric locus is a circle of center O and radius OA, without the points A and B (the red circle in Fig. 1).

Conversely.

If $M \in (GO, OA) \setminus \{A, B\}$, the line AM intersects the two circles in M_1 and M_2 respectively.

We consider the projections of the points O_1, O_2, O on the line M_1M_2 in E, F, G respectively. Because $O_1O = k \cdot OO_2$ it results that $EG = k \cdot GF$.

Making the notations: $M_1E \equiv EA = x$ and $AF \equiv FM_2 = y$ we obtain that

$$M_1M = M_1A + AM = M_1A + 2AG = 2x + 2(EG - EA) =$$

$$= \left[2x + 2\frac{k}{k+1}(x+y) - x\right] = \frac{k}{k+1}(2x + 2y) = \frac{k}{k+1}M_1M.$$

For $k = 2$ we find the Problem IV from [5].

Open Problem 9.

9.1. The same problem if instead of two circles one considers two ellipses, or one ellipse and one circle.

9.2. The same problem in *3D,* considering instead of two circles two spheres (their surfaces) whose intersection is a circle $\mathcal{C}$. Drawing a line passing through the circumference of $\mathcal{C}$, it will intersect the two spherical surfaces in other two points M_1 and respectively M_2.
<u>Conjecture</u>: The geometric locus of the point M which divides the segment M_1M_2 in a ratio k (i.e. $M_1M = k \cdot MM_2$) includes the spherical surface of center O (where O is the point that divides the segment of line that connects the two sphere centers O_1 and respectively O_2 into the ratio k, i.e. $O_1O = k \cdot OO_2$) and radius OA, without the intersection circle $\mathcal{C}$.

A partial proof is this: if the line M_1M_2 which intersect the two spheres is the same plane as the line O_1O_2 then the *3D* problem is reduce to a *2D* problem and the locus is a circle of radius OA and center O defined as in the original problem, where the point A belongs to the circumference of $\mathcal{C}$ (except two points). If we consider all such cases (infinitely many actually), we get a sphere of radius OA (from which we exclude the intersection circle $\mathcal{C}$) and centered in O (A can be any point on the circumference of intersection circle $\mathcal{C}$).

The locus has to be investigated for the case when M_1M_2 and O_1O_2 are in different planes.

9.3. What about if instead of two spheres we have two ellipsoids, or a sphere and an ellipsoid?

References:

[1] Cătălin Barbu, *Teorema lui Smarandache*, in his book "Teoreme fundamentale din geometria triunghiului", Chapter II, Section II.57, p. 337, Editura Unique, Bacău, 2008.

[2] József Sándor, *Geometric Theorems, Diophantine Equations, and Arithmetic Functions*, AR Press, pp. 9-10, Rehoboth 2002.

[3] F. Smarandache, *Nine Solved and Nine Open Problems in Elementary Geometry*, in arXiv.org at http://arxiv.org/abs/1003.2153 .

[4] F. Smarandache, *Problèmes avec et sans… problèmes!*, pp. 49 & 54-60, Somipress, Fés, Morocco, 1983.

[5] The Admission Test at the Polytechnic Institute, *Problem IV*, 1987, Romania.

[6] Florentin Smarandache, *Proposed Problems of Mathematics (Vol. II),* University of Kishinev Press, Kishinev, Problem 58, pp. 38-39, 1997.

[7] Cătălin Barbu, *Smarandache's Cevian Triangle Theorem in the Einstein Reletivistic Velocity Model of Hyperbolic Geometry*, in viXra.org International Scientific Archives, http://vixra.org/abs/1003.0254 and http://vixra.org/pdf/1003.0254v1.pdf

[8] Cătălin Barbu, *Smarandache's Pedal Polygon Theorem in the Poincaré Disc Model of Hyperbolic Geometry*, in viXra.org International Scientific Archives, http://vixra.org/abs/1003.0245 and http://vixra.org/pdf/1003.0245v1.pdf

[9] Cătălin Barbu, *Smarandache's Cevian Triangle Theorem in The Einstein Relativistic Velocity Model of Hyperbolic Geometry*, "Progress in Physics", University of New Mexico, Vol. 3, 69-70, 2010.